Telling Time Unit

- A Free Mini-Unit

Made by Love to Learn, 2013

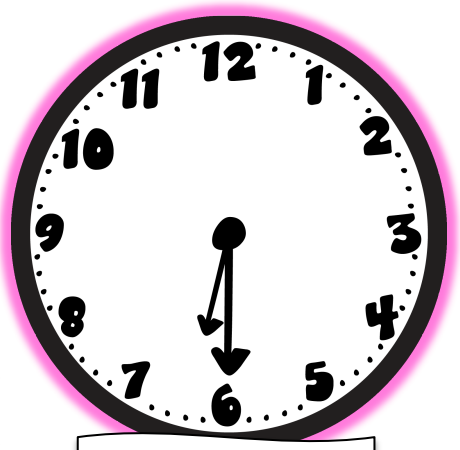

6:30

Tick Tock

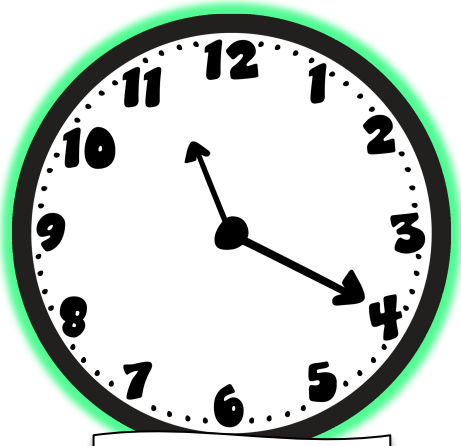

11:20

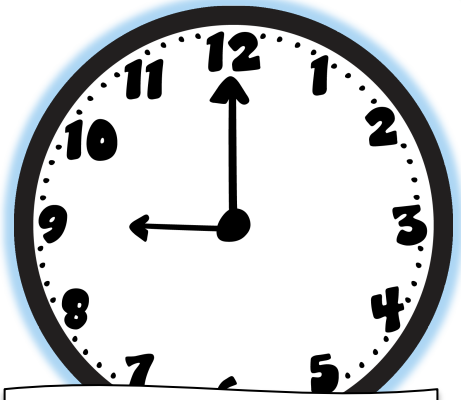

9:00

Fonts & Graphics:

Fonts, frames, backgrounds & graphics provided by:

http://rowdyinroom300.blogspot.ca

Graphics From the Pond
http://frompond.blogspot.com

http://www.teacherspayteachers.com/Store/Teaching-In-A-Small-Town

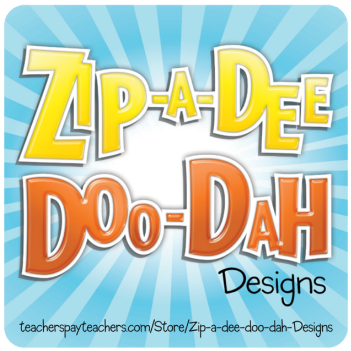

http://www.teacherspayteachers.com/Store/Zip-a-dee-doo-dah-Designs

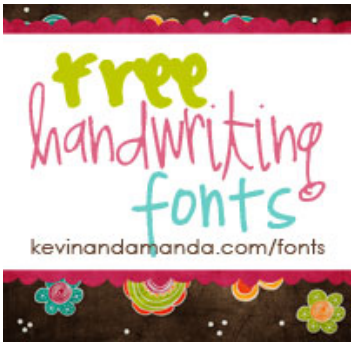

Copyright © 2013 Love to Learn
All rights reserved by author.
Permission to copy for single classroom use only.

Instructions:

This freebie is designed to help you supplement teaching time to your students. This unit focuses on both digital and analog clocks and telling time to the hour, half hour, quarter after and quarter to. In this unit you will find:

"At What Time?" - Students write the digital time and draw the analog clock hands for four events.

"What Do You Do?" - Students describe what they do at each of the times shown on the clocks.

"A.M. or P.M.?" - Students record whether each clock & description occurs during the a.m. or p.m.

"Digital Time" - Students record the digital time to match each analog clock.

"Analog Time" - Students record the analog clock hands to match the digital time.

"What Time is it?" - Students match the digital and analog clocks then record both on the recording sheet. Two versions included.

Answer keys included

Thank you and enjoy!
- Love to Learn, 2013

Name: _____

At What Time?

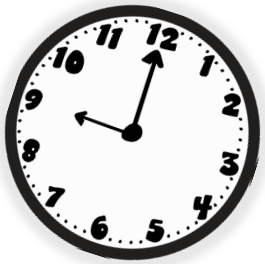

Decide at what time you do each event or activity. Draw the analog clock hands and write the digital time to match the time. Include a.m. or p.m. in the box provided.

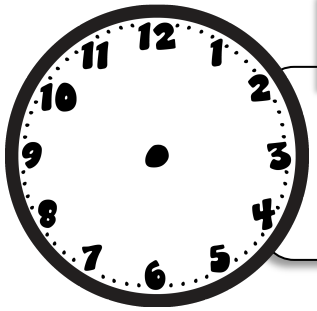

WAKE UP FOR SCHOOL

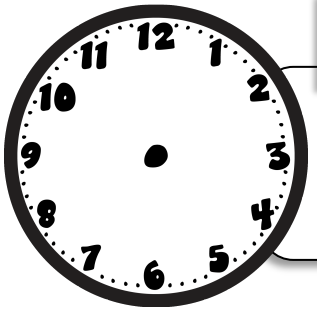

EAT DINNER

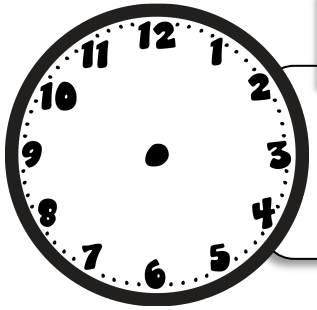

EAT LUNCH

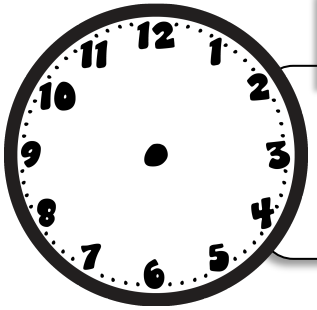

GO TO SLEEP

© Love to Learn, 2013

Name: _____

What Do You Do?

Look at each clock. Write down what you do at each time shown on the clocks.

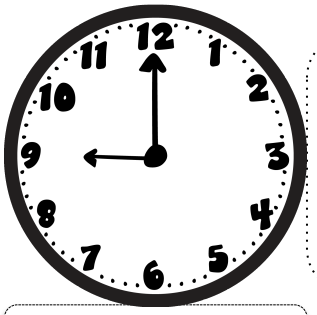

In the morning

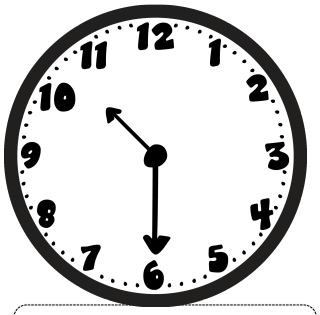

In the morning

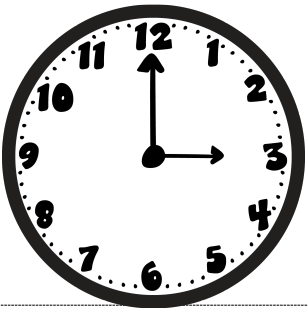

In the afternoon

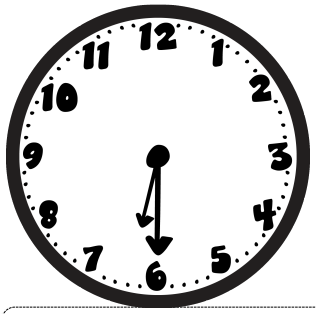

In the evening

© Love to Learn, 2013

Name: _____

A.M. or P.M.?

Look at each clock and the description of what is happening at that time. In the box, write down whether it is a.m. or p.m.:

1.

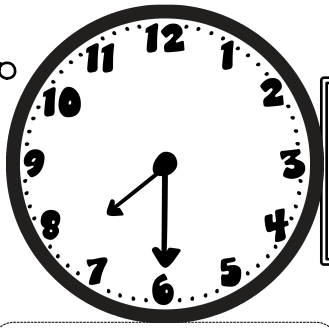

You are waking up.

2.

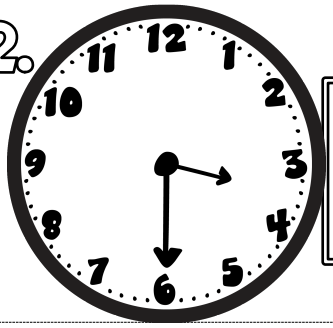

You are leaving school.

3.

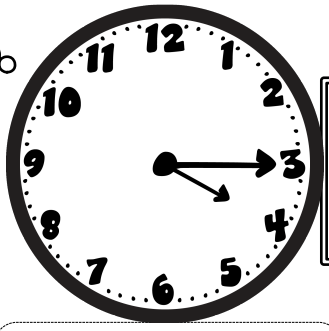

You are playing with your friends.

4.

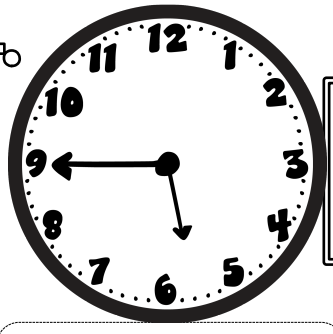

You are eating dinner.

5.

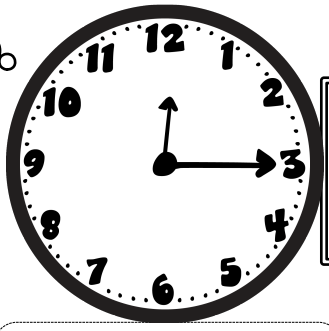

You are eating lunch.

6.

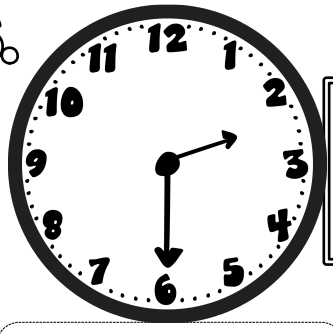

You are asleep.

© Love to Learn, 2013

Name: _____

Digital Time

Write the digital time to match each analog clock face:

1.

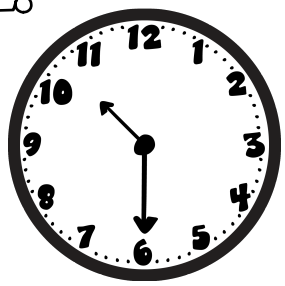

2.

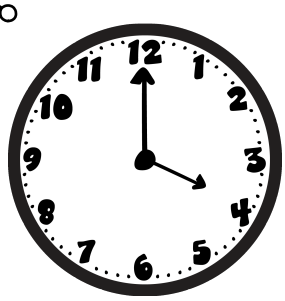

3.

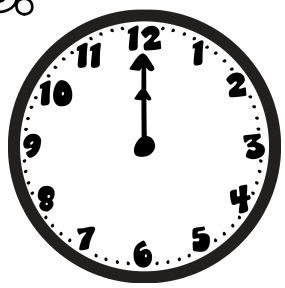

4.

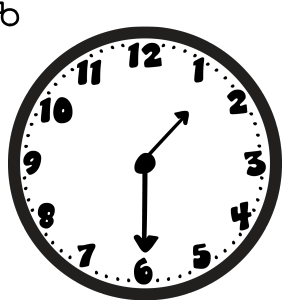

5.

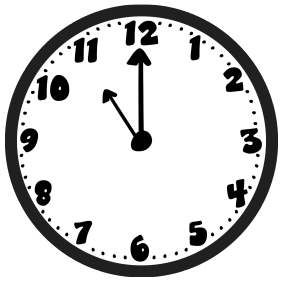

6.

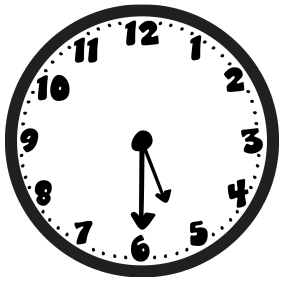

7.

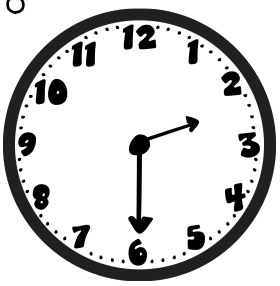

8.

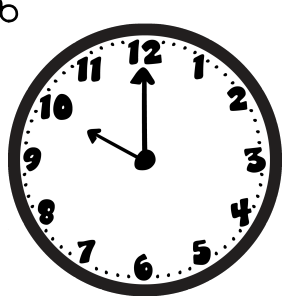

© Love to Learn, 2013

Name: _____

Digital Time

Write the digital time to match each analog clock face:

1.

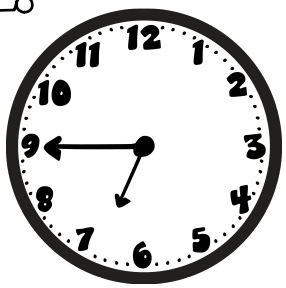

2.

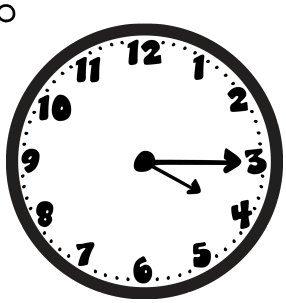

3.

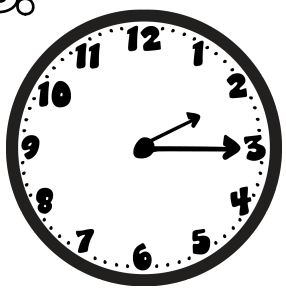

4.

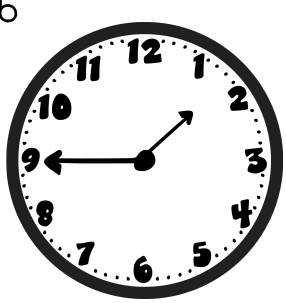

5.

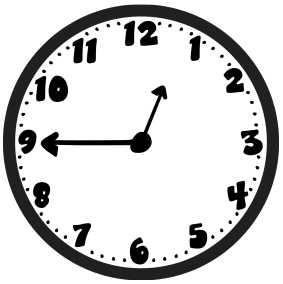

6.

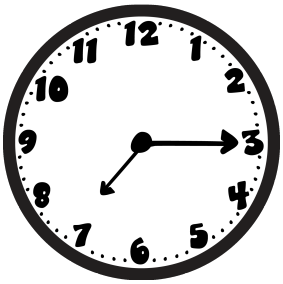

7.

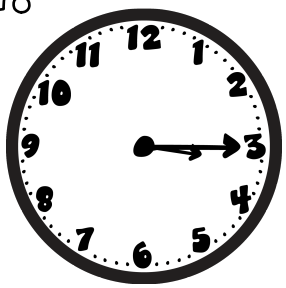

8.

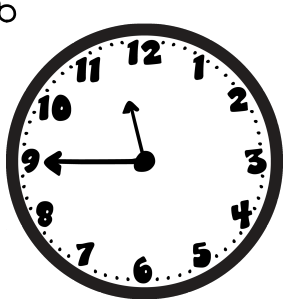

© Love to Learn, 2013

Name: _____

Analog Time

Draw the analog clock hands to match each digital time:

1.

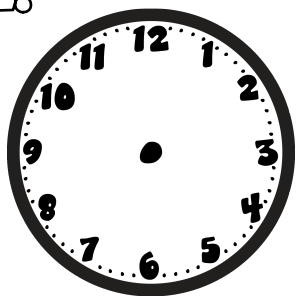

9:30

2.

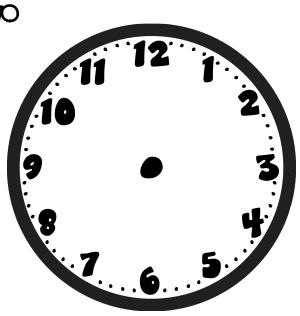

2:00

3.

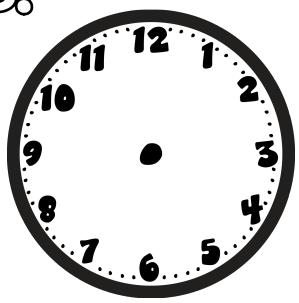

12:30

4.

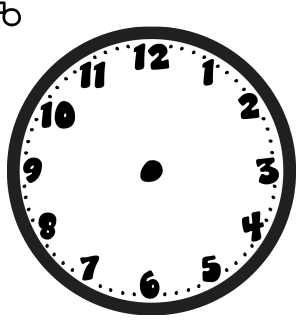

7:30

5.

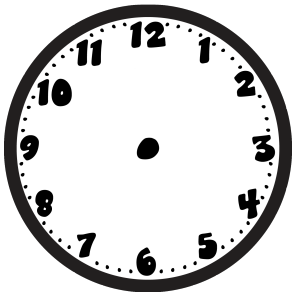

6:00

6.

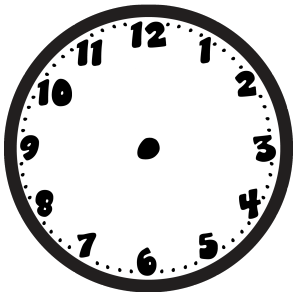

11:30

7.

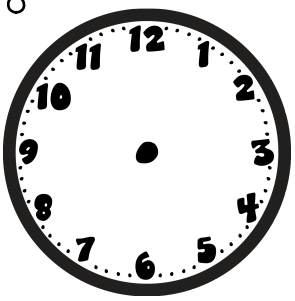

3:00

8.

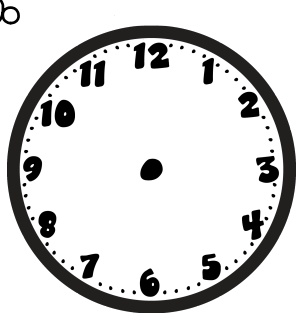

8:00

© Love to Learn, 2013

Name: _____

Analog Time

Draw the analog clock hands to match each digital time:

1.

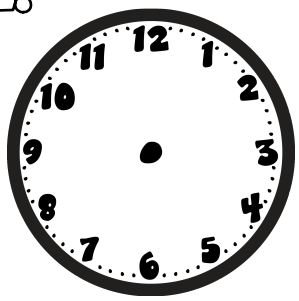

3:15

2.

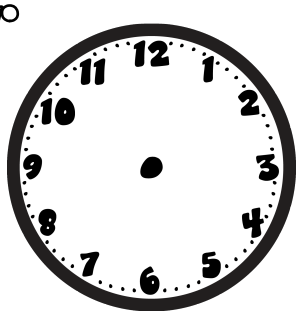

6:45

3.

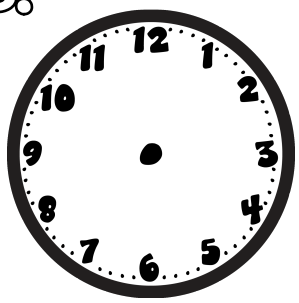

10:15

4.

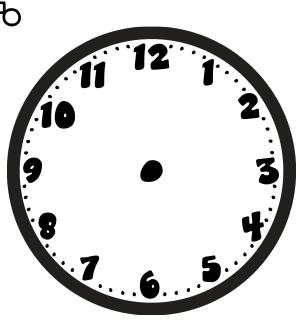

12:45

5.

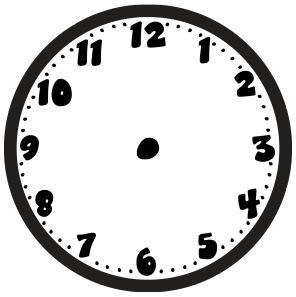

1:15

6.

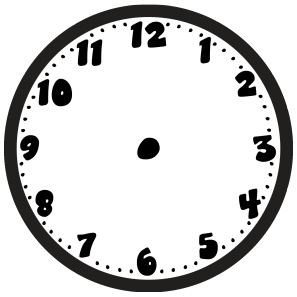

10:45

7.

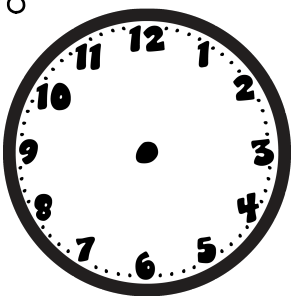

3:45

8.

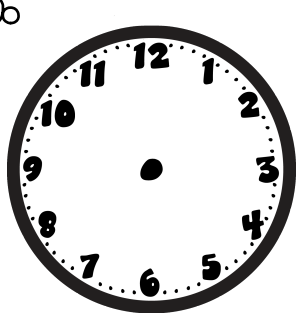

7:15

© Love to Learn, 2013

Name: Answer Key

Analog Time

Draw the analog clock hands to match each digital time:

1.

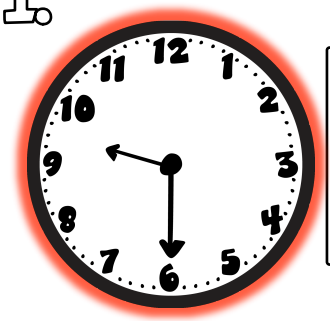

9:30

2.

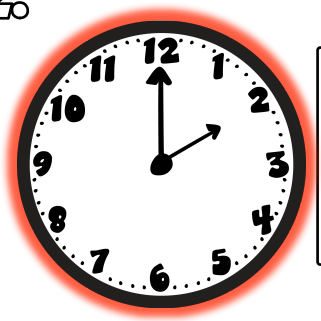

2:00

3.

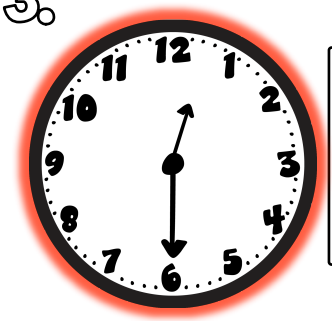

12:30

4.

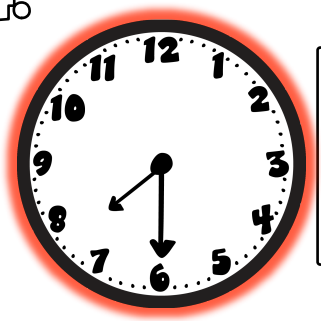

7:30

5.

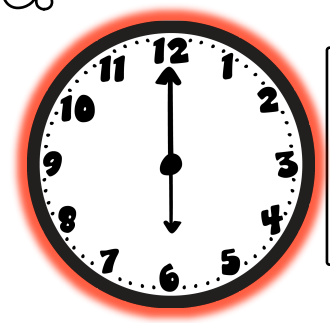

6:00

6.

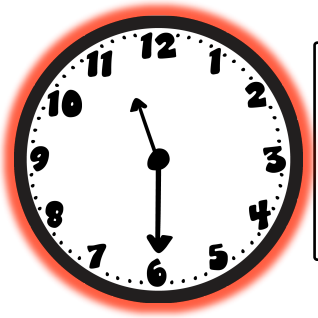

11:30

7.

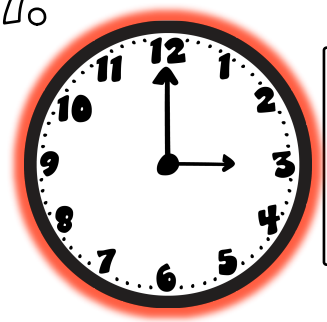

3:00

8.

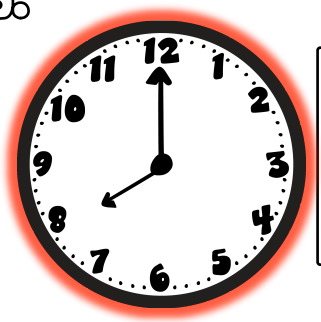

8:00

© Love to Learn, 2013

Name: Answer Key

Analog Time

Draw the analog clock hands to match each digital time:

1.

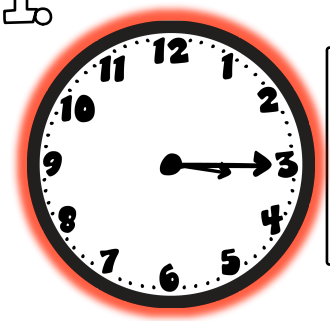

3:15

2.

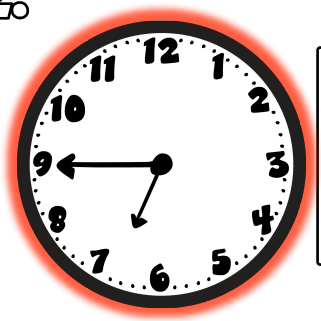

6:45

3.

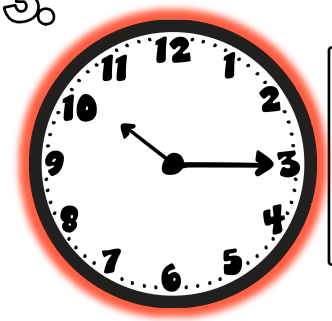

10:15

4.

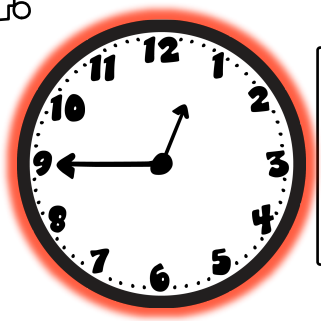

12:45

5.

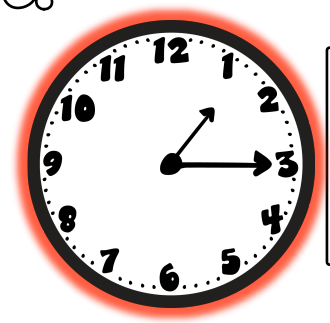

1:15

6.

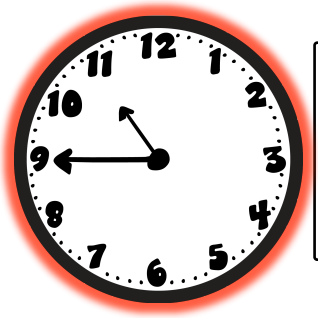

10:45

7.

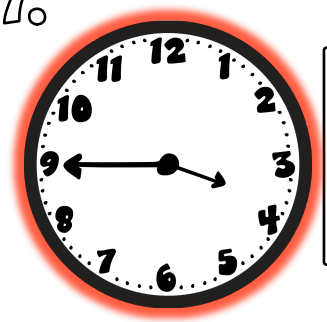

3:45

8.

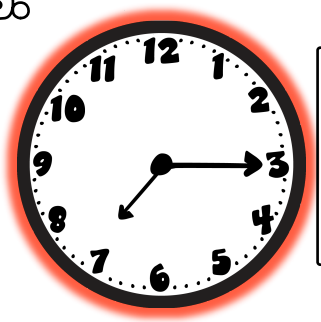

7:15

© Love to Learn, 2013

Name: _____

What Time is it?

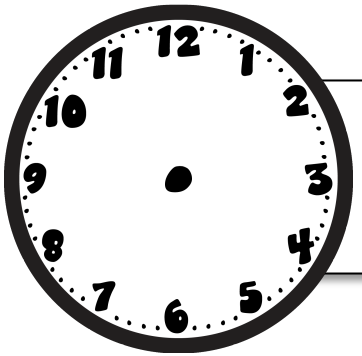

:

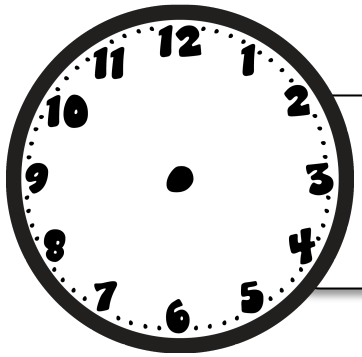

:

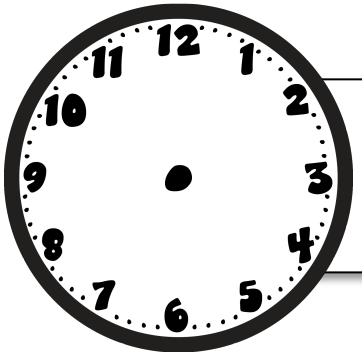

:

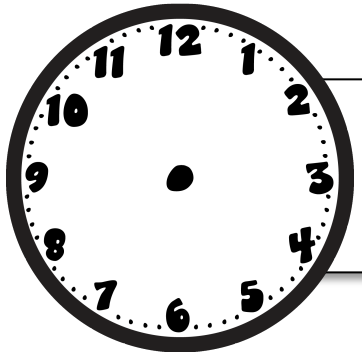

:

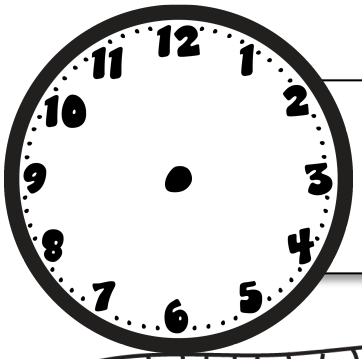

:

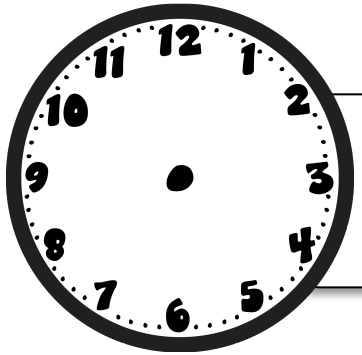

:

© Love to Learn, 2013

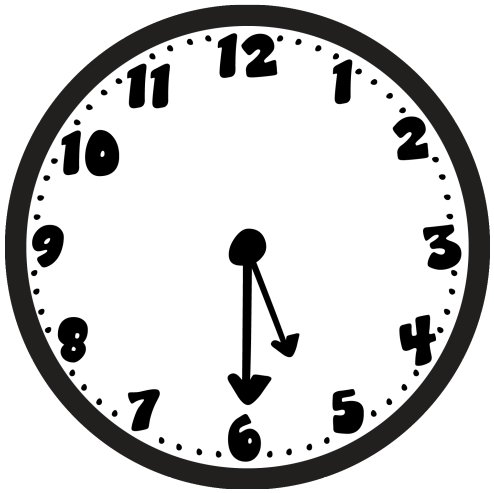

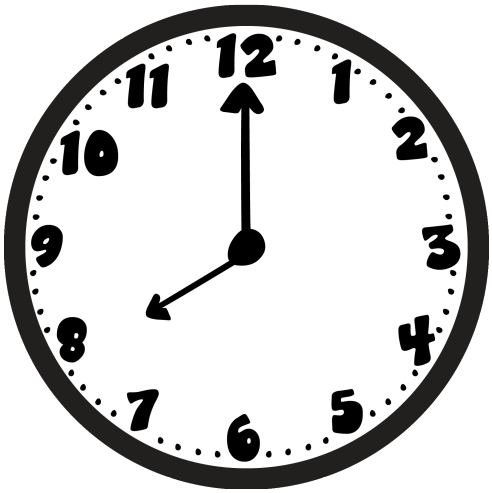

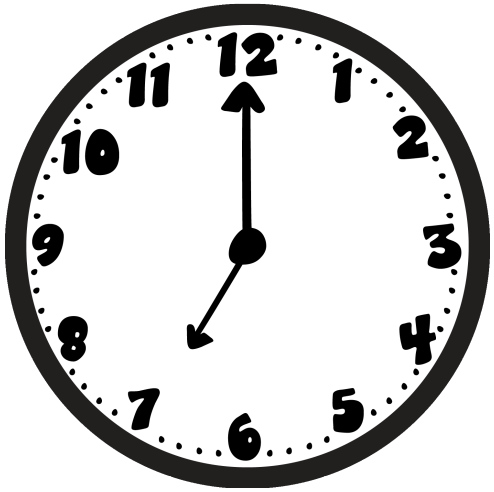

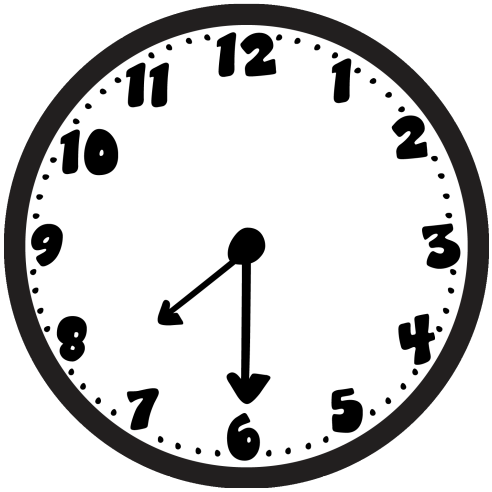

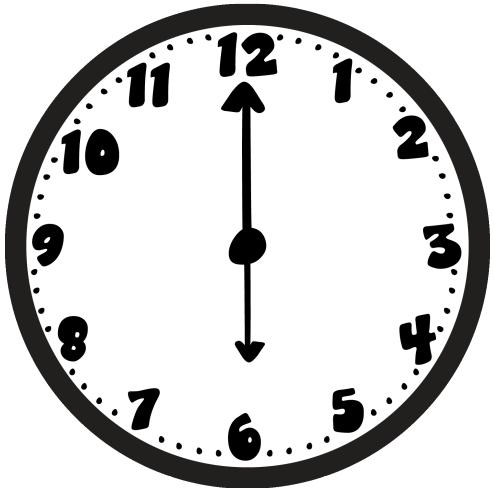

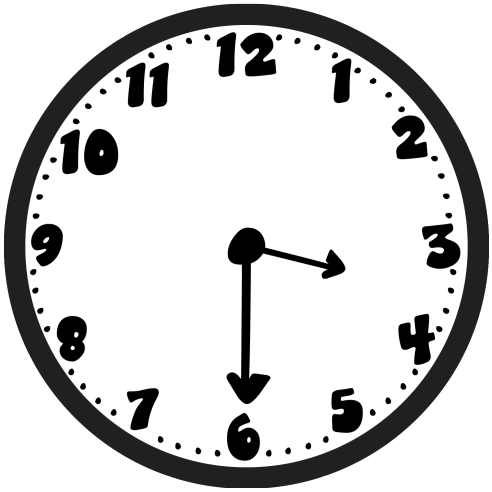

© Love to Learn, 2013

6:00

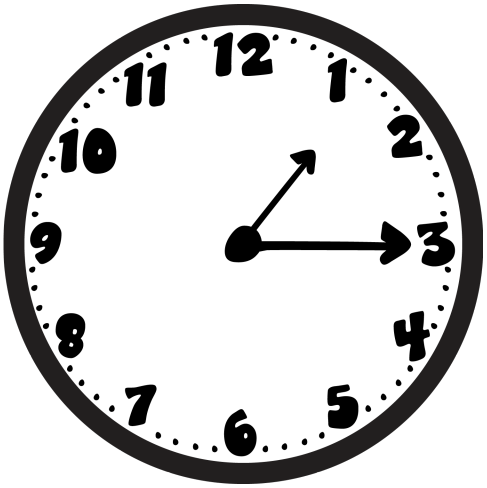

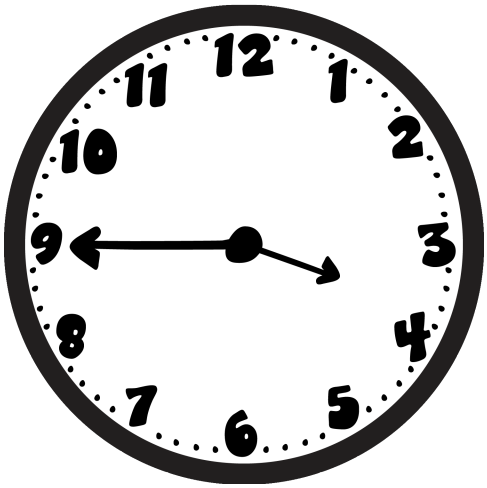

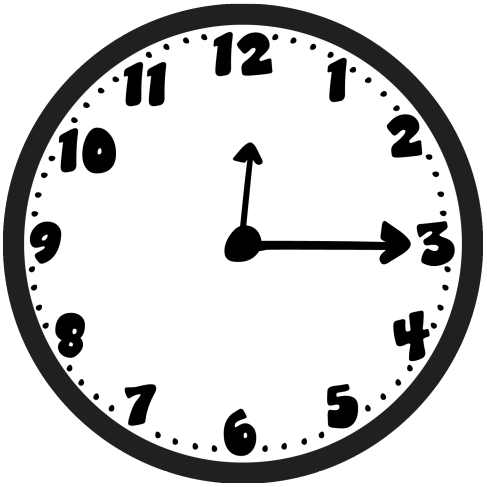

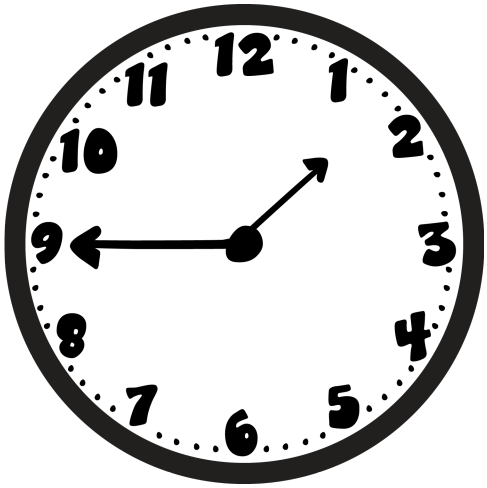

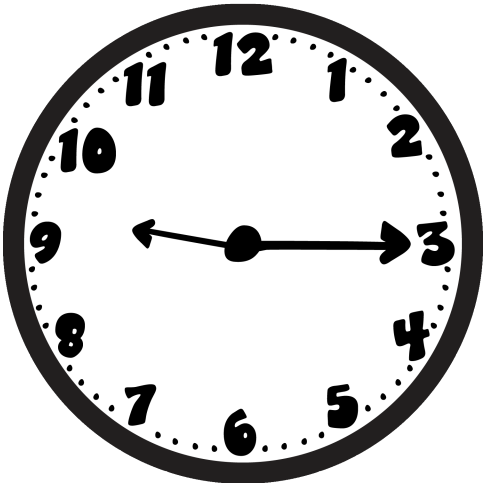

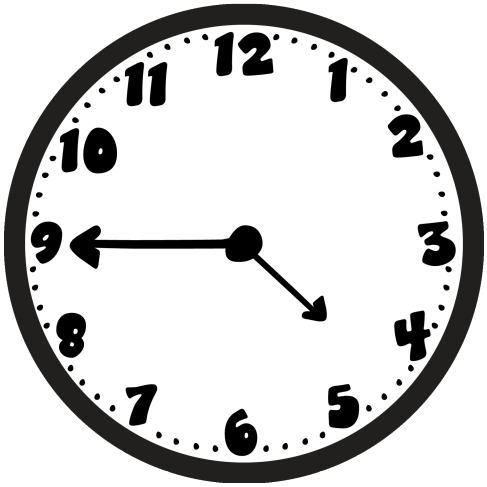

7:00

8:00

3:30

5:30

7:30

© Love to Learn, 2013

© Love to Learn, 2013

12:15

1:15

9:15

1:45

3:45

4:45

© Love to Learn, 2013

Name: Answer Key

What Time is it?

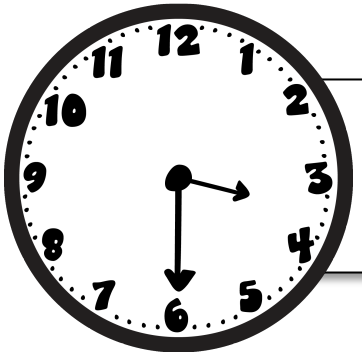

3:30

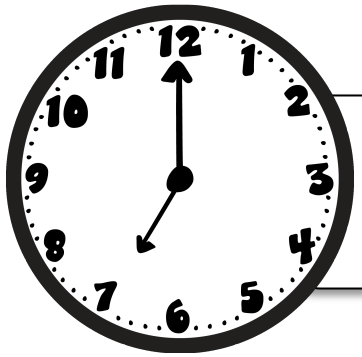

7:00

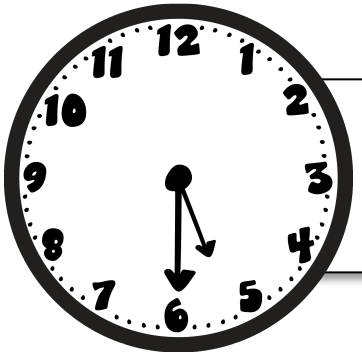

5:30

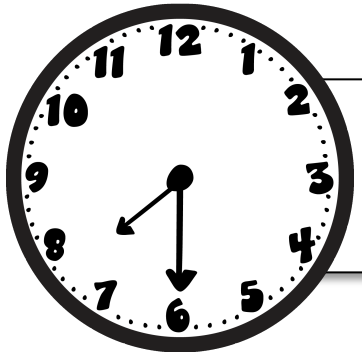

7:30

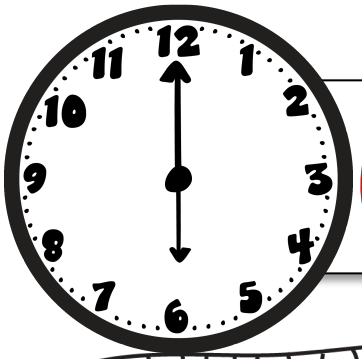

6:00

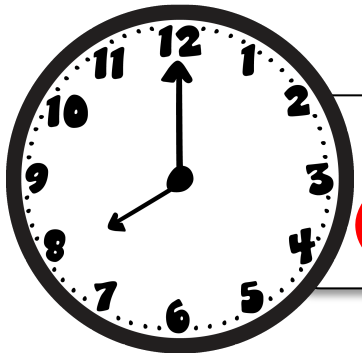

8:00

© Love to Learn, 2013

Name: Answer Key

What Time is it?

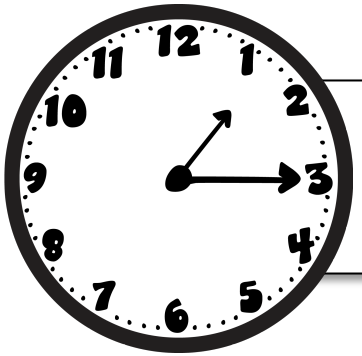

1:15

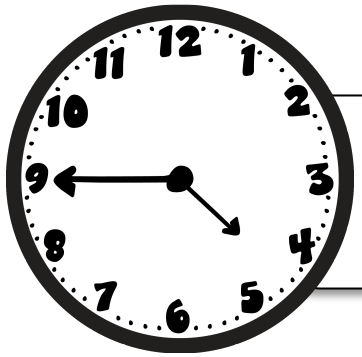

4:45

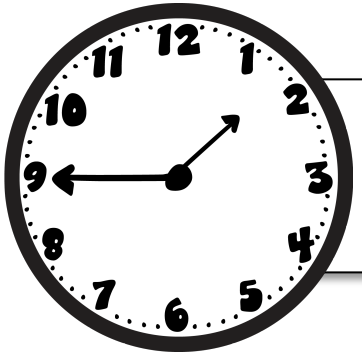

1:45

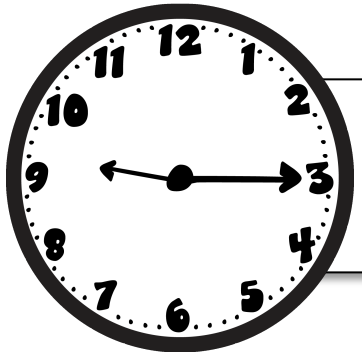

9:15

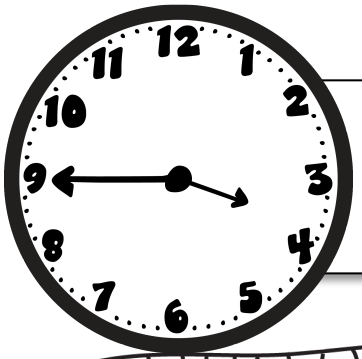

3:45

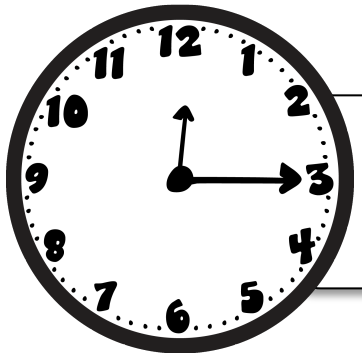

12:15

© Love to Learn, 2013

Telling Time Answer Key

A.M. or P.M.?

1. a.m.
2. p.m.
3 p.m.
4 p.m.
5. p.m.
6. a.m.

Digital Time
(hour and half hour)

1. 10:30
2. 4:00
3 12:00
4. 1:30
5. 11:00
6. 5:30
7. 2:30
8. 10:00

Digital Time
(quarter after and quarter to)

1. 6:45
2. 4:15
3. 2:15
4. 1:45
5. 12:45
6. 7:15
7. 3:15
8. 11:45

© Love to Learn, 2013

Thank you very much for your download of this unit, it is greatly appreciated.
Please contact me at lovetolearn2012@gmail.com if you have any questions or comments.
Please visit my Teachers Pay Teachers store for more units and freebies!
Hope you enjoy telling time with your students!

- Love to Learn, 2013